Nome: _____ Data: .....

CLASSE PRIMA E SECONDA

Matematica in gioco

NUMERI DEL GIORNO 20 e 23

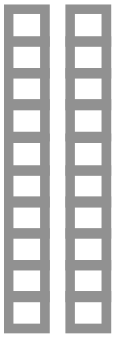

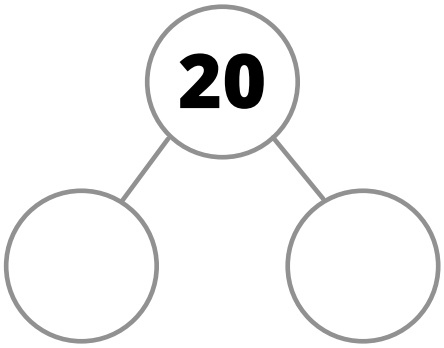

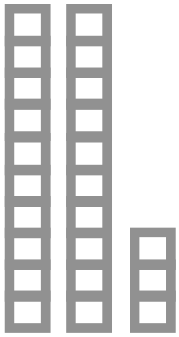

Scrivi il numero in parola

= .....

Scomponi in somma di addendi:

____ + ____ = ____

da	u

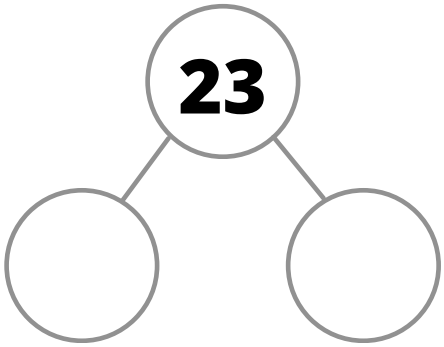

Scrivi il numero in parola

= .....

Scomponi in somma di addendi:

____ + ____ = ____

da	u