PER HALLOWEEN I COMPONENTI DI UNA FAMIGLIA DI MOSTRI SI SONO TRAVESTITI DA POLIGONI! SOLO CHE ALCUNI DI LORO NON SONO RIUSCITI NEL LORO SCOPO. CIRCONDA I NON POLIGONI, SCRIVI POI DI FIANCO AD OGNI MOSTRO IL NOME DEL SUO TRAVESTIMENTO..

Matematica in gioco

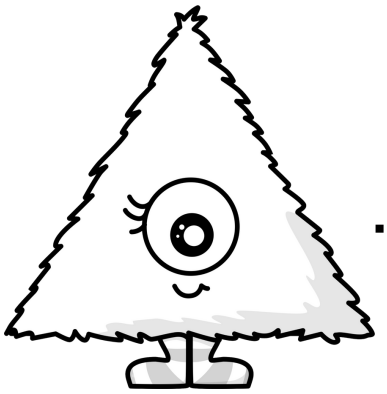

.....

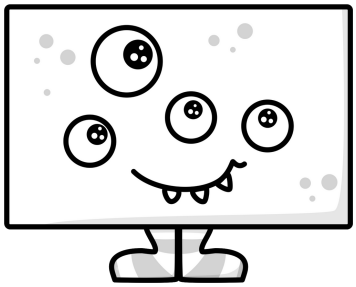

.....

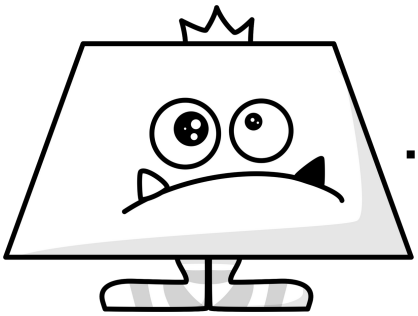

.....

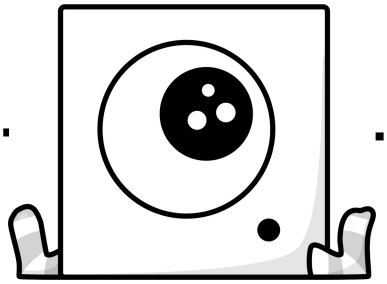

.....

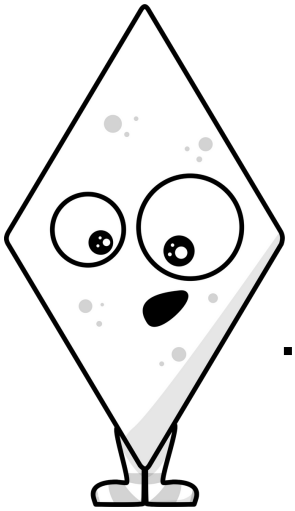

.....

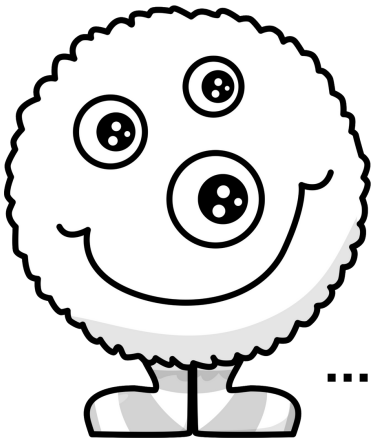

.....

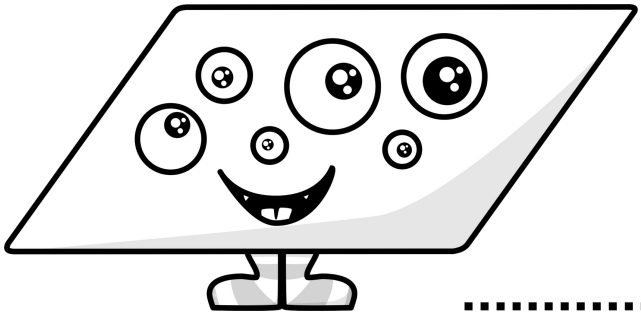

.....

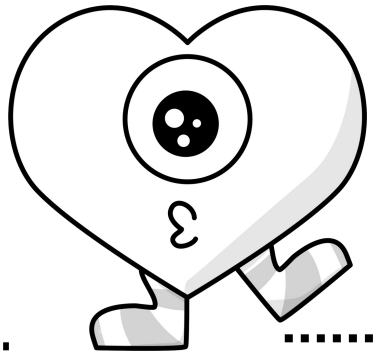

.....