FRAZIONI CON I NUMICON

Matematica in gioco

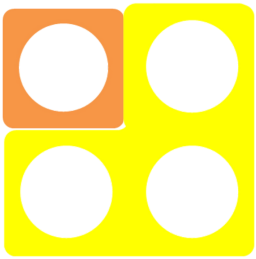

Osserva le immagini e scrivi il valore di ogni frazione del totale in base al colore come nell'esempio:

GIALLO: $\frac{3}{4}$

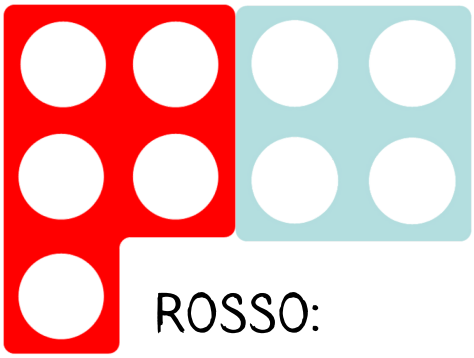

ROSA:

ROSSO:

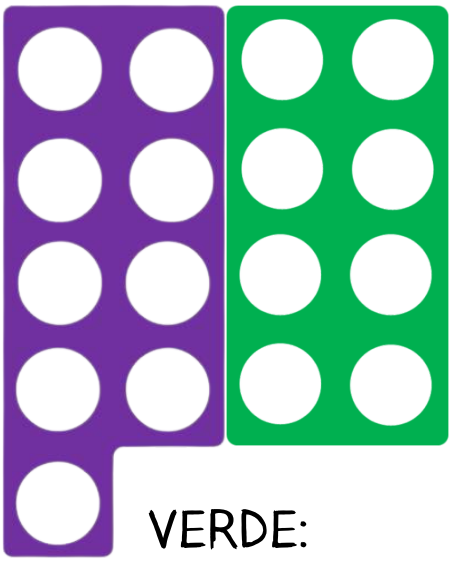

VERDE:

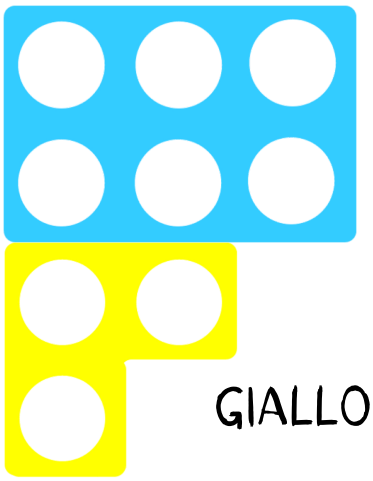

GIALLO:

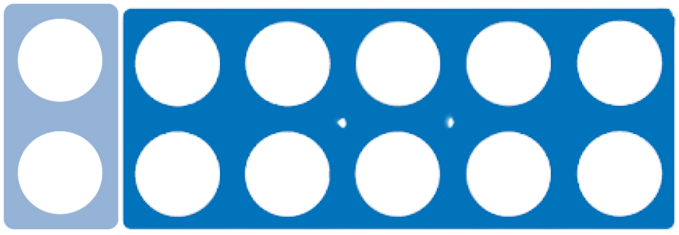

AZZURRO:

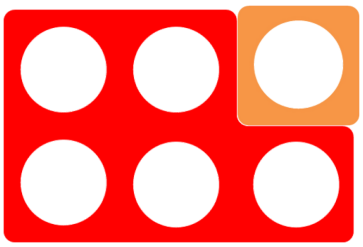

ROSSO:

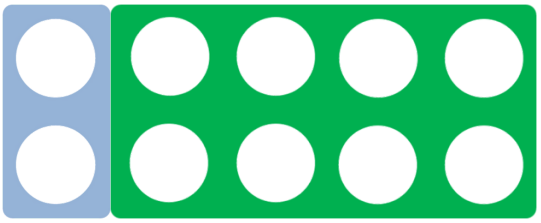

VERDE: